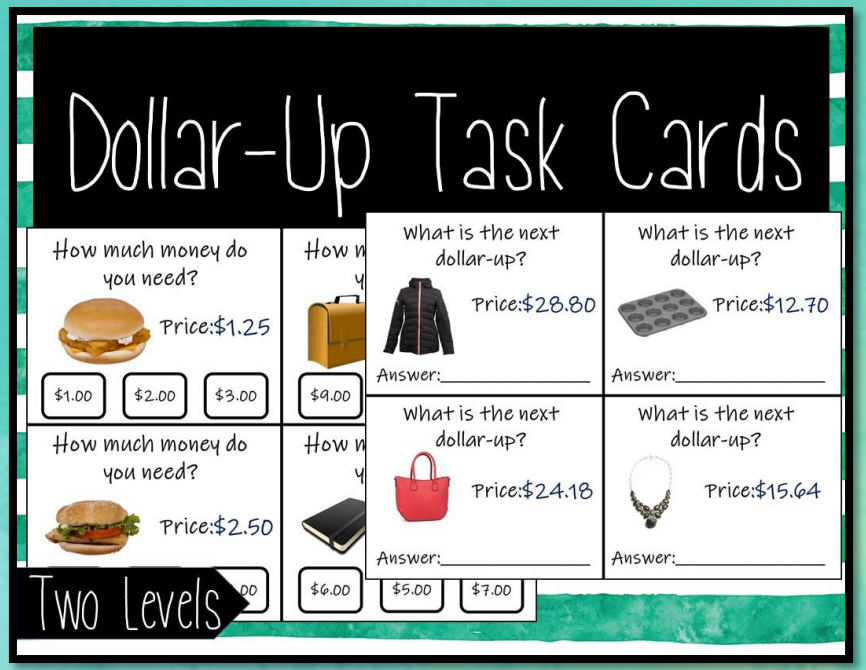

Included: 184 cards total. 92 level 1 task cards identifying the next dollar-up given 3 choices and 92 task cards without answer choices. Students can work in a group or independently

Thank you for your purchase! If you find a typo please contact me so I can fix it for you!

Directions for printing: Print slides ,I recommend laminating for extended use.
Ideas for use: Can be used for life skills centers. Use a dry erase marker, paperclip, or clothespin to show answers.

SPED And Tacos

Follow me on Instagram and Facebook: @spedandtacos

Don't forget to leave feedback to get your TPT Credits!

Credits:

Pixabay

Copyright © 2018 SPED And Tacos. All rights reserved. This product is to be used by the original downloader only. Copying for more than one teacher, classroom, department, school, or school system is prohibited

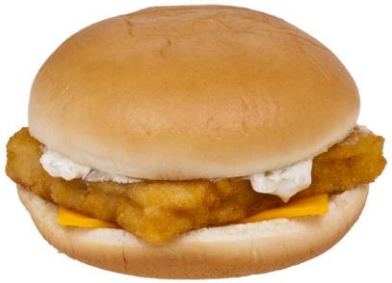

How much money do you need?

Price:$1.25

$1.00 | $2.00 | $3.00

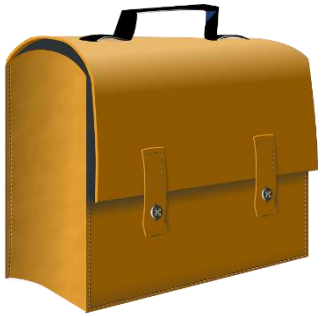

How much money do you need?

Price:$8.50

$9.00 | $10.00 | $8.00

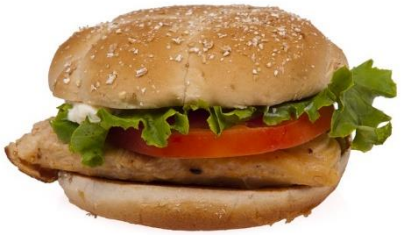

How much money do you need?

Price:$2.50

$2.00 | $4.00 | $3.00

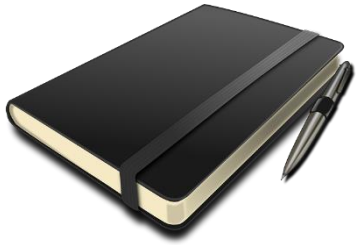

How much money do you need?

Price:$5.75

$6.00 | $5.00 | $7.00

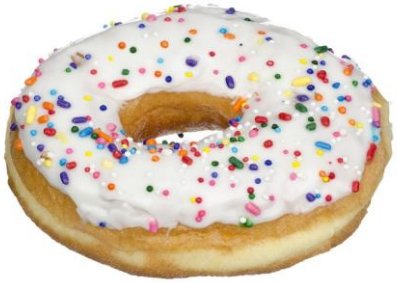

How much money do you need?

Price:$0.75

$3.00 | $1.00 | $2.00

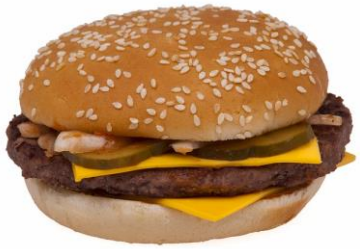

How much money do you need?

Price:$1.75

$3.00 | $1.00 | $2.00

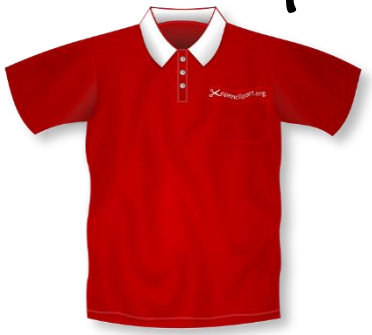

How much money do you need?

Price:$6.40

$6.00 | $7.00 | $5.00

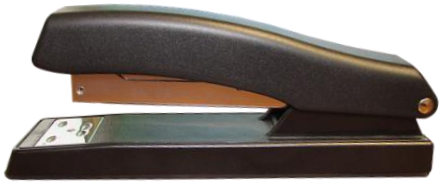

How much money do you need?

Price:$3.15

$4.00 | $2.00 | $3.00

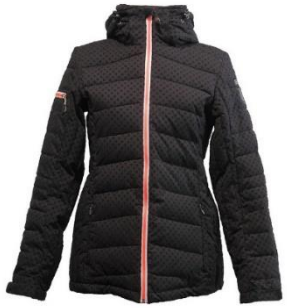

How much money do you need?

Price:$28.80

$28.00 | $30.00 | $29.00

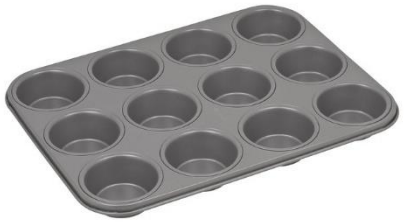

How much money do you need?

Price:$12.70

$13.00 | $11.00 | $12.00

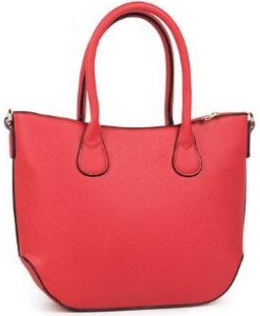

How much money do you need?

Price:$24.18

$25.00 | $27.00 | $24.00

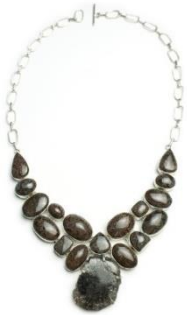

How much money do you need?

Price:$15.64

$14.00 | $16.00 | $15.00

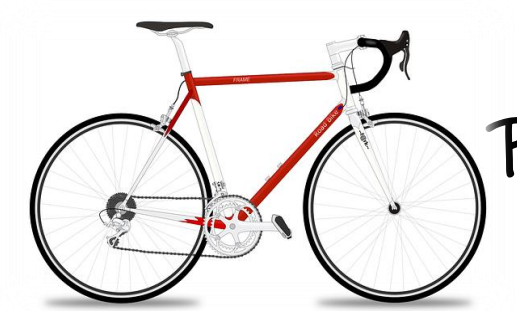

How much money do you need?

Price:$47.32

$49.00 | $47.00 | $48.00

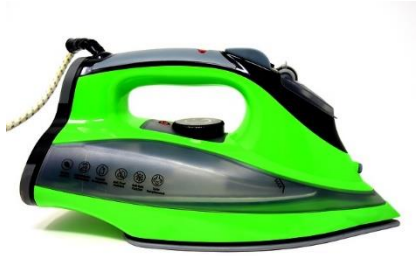

How much money do you need?

Price:$31.88

$31.00 | $30.00 | $32.00

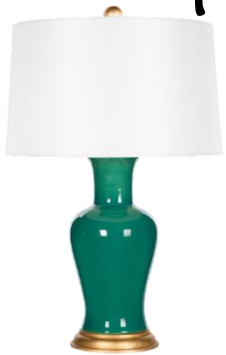

How much money do you need?

Price:$17.88

$18.00 | $17.00 | $19.00

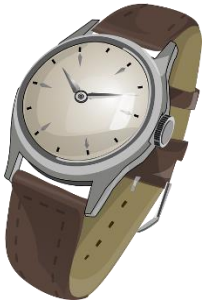

How much money do you need?

Price:$54.72

$53.00 | $55.00 | $54.00

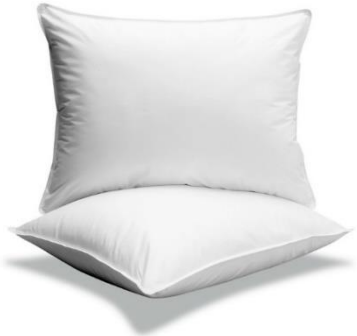

How much money do you need?

Price:$19.87

$21.00 | $19.00 | $20.00

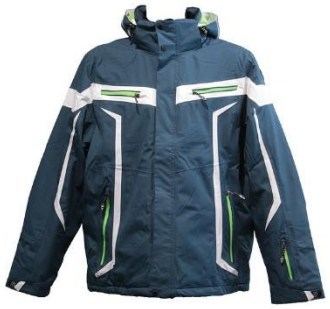

How much money do you need?

Price:$45.90

$46.00 | $44.00 | $45.00

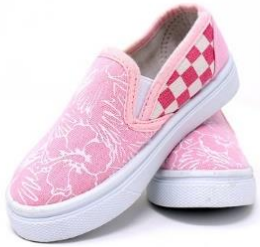

How much money do you need?

Price:$14.50

$16.00 | $14.00 | $15.00

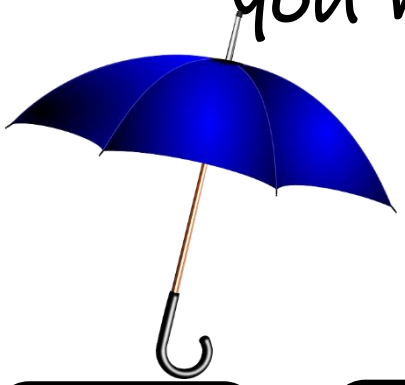

How much money do you need?

Price:$16.75

$17.00 | $16.00 | $15.00

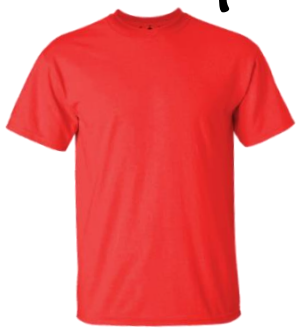

How much money do you need?

Price:$7.30

$8.00 | $6.00 | $7.00

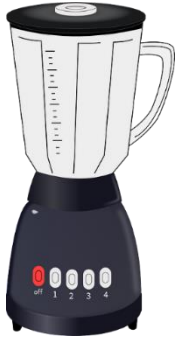

How much money do you need?

Price:$22.60

$21.00 | $22.00 | $23.00

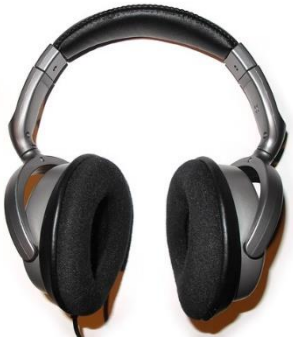

How much money do you need?

Price:$50.19

$51.00 | $50.00 | $52.00

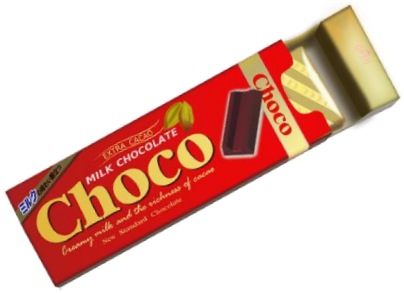

How much money do you need?

Price:$2.98

$3.00 | $4.00 | $2.00

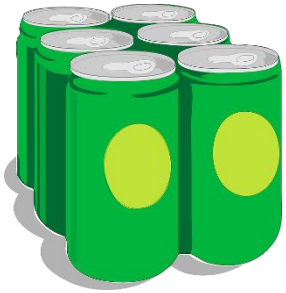

How much money do you need?

Price:$3.50

$3.00 | $4.00 | $2.00

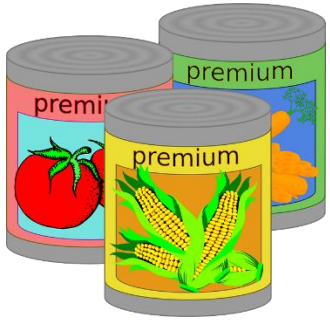

How much money do you need?

Price:$2.25

$2.00 | $4.00 | $3.00

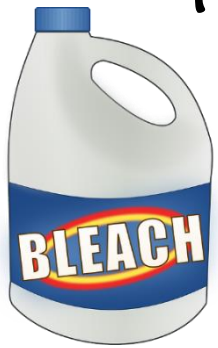

How much money do you need?

Price:$4.88

$5.00 | $4.00 | $3.00

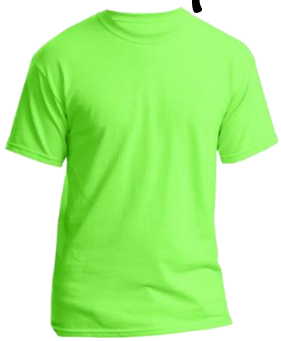

How much money do you need?

Price:$9.97

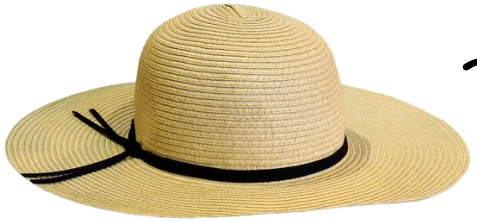

$9.00 | $11.00 | $10.00

How much money do you need?

Price:$11.89

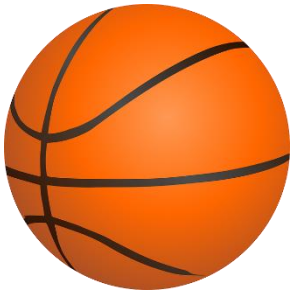

$12.00 | $11.00 | $13.00

How much money do you need?

Price:$21.77

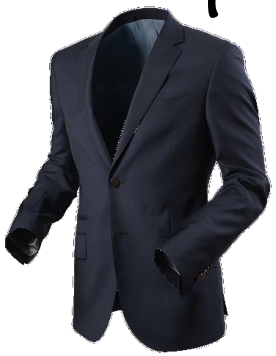

$22.00 | $21.00 | $23.00

How much money do you need?

Price:$75.50

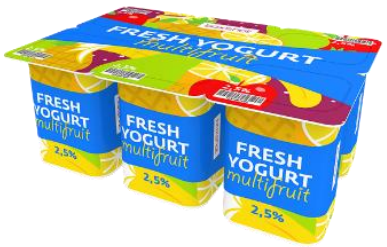

$74.00 | $75.00 | $76.00

How much money do you need?

Price:$3.88

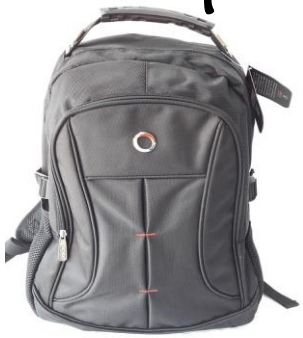

$4.00 | $3.00 | $2.00

How much money do you need?

Price:$14.26

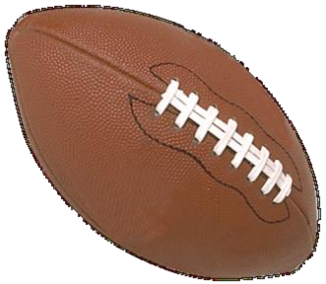

$15.00 | $13.00 | $14.00

How much money do you need?

Price:$10.65

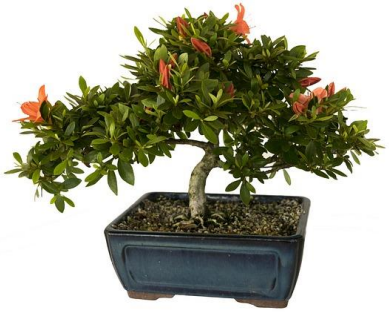

$11.00 | $9.00 | $10.00

How much money do you need?

Price:$29.10

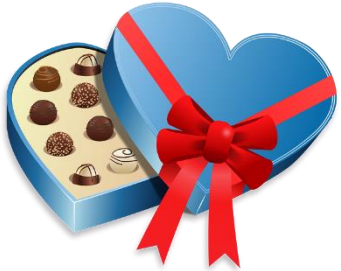

$29.00 | $28.00 | $30.00

How much money do you need?

Price:$7.50

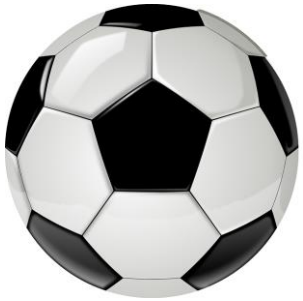

$6.00 | $7.00 | $8.00

How much money do you need?

Price:$8.39

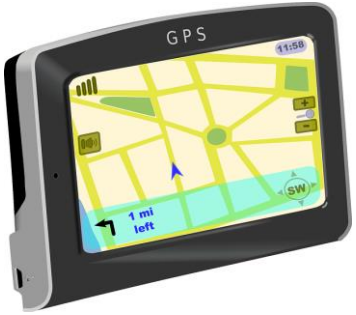

$9.00 | $7.00 | $8.00

How much money do you need?

Price:$49.15

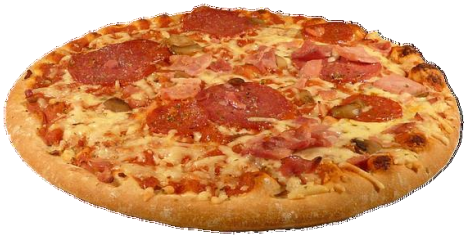

$49.00 | $50.00 | $48.00

How much money do you need?

Price:$9.05

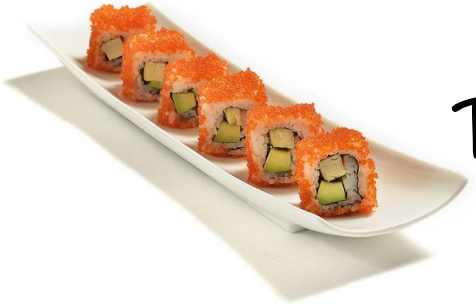

$10.00 | $8.00 | $9.00

How much money do you need?

Price:$13.80

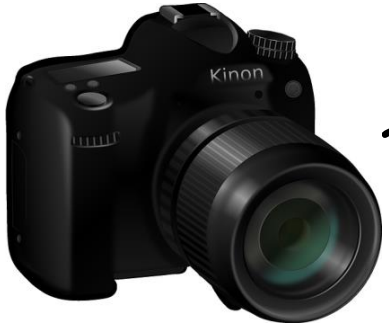

$14.00 | $13.00 | $12.00

How much money do you need?

Price:$59.50

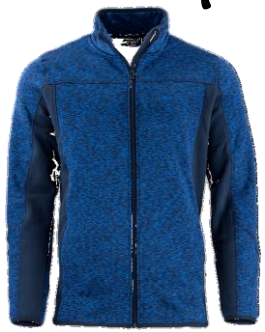

$58.00 | $59.00 | $60.00

How much money do you need?

Price:$24.79

$25.00 | $24.00 | $23.00

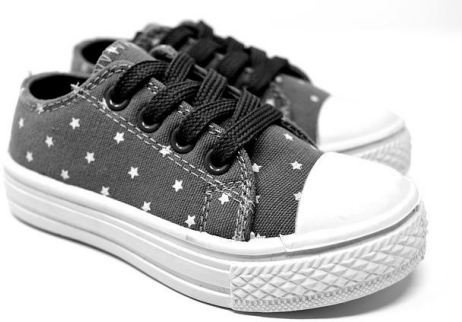

How much money do you need?

Price:$16.25

$17.00 | $15.00 | $16.00

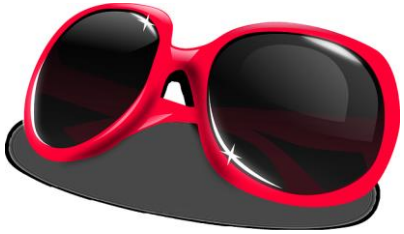

How much money do you need?

Price:$21.77

$22.00 | $21.00 | $20.00

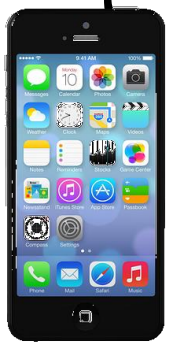

How much money do you need?

Price:$69.05

$70.00 | $68.00 | $69.00

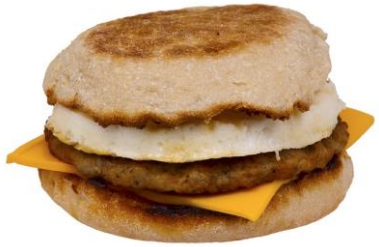

How much money do you need?

Price:$6.19

$7.00 | $5.00 | $6.00

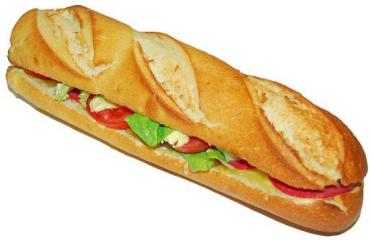

How much money do you need?

Price:$10.32

$11.00 | $9.00 | $10.00

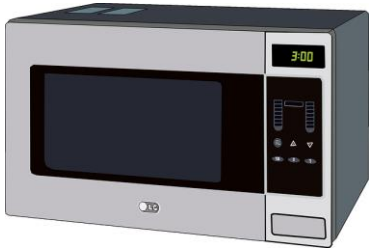

How much money do you need?

Price:$18.98

$19.00 | $18.00 | $17.00

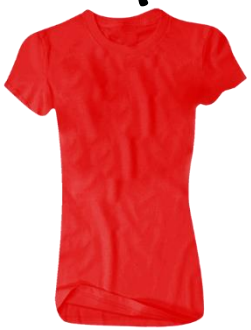

How much money do you need?

Price:$15.88

$15.00 | $14.00 | $16.00

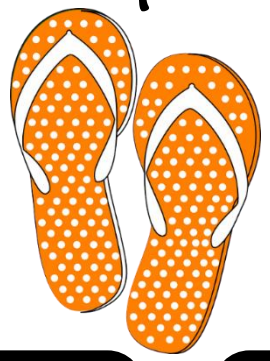

How much money do you need?

Price:$13.55

$14.00 | $15.00 | $13.00

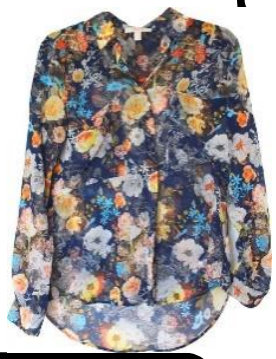

How much money do you need?

Price:$20.99

$21.00 | $19.00 | $20.00

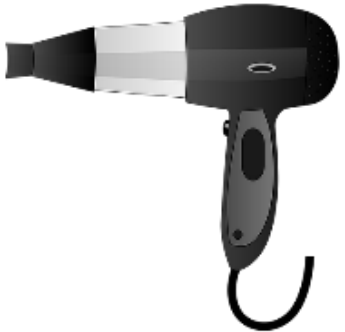

How much money do you need?

Price:$27.75

$28.00 | $27.00 | $26.00

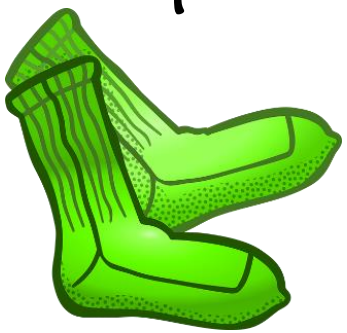

How much money do you need?

Price:$9.25

$8.00 | $10.00 | $9.00

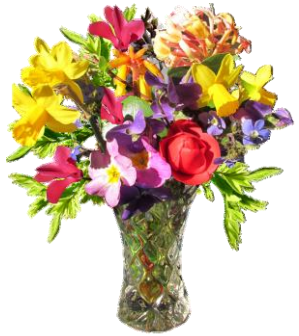

How much money do you need?

Price:$23.90

$24.00 | $23.00 | $22.00

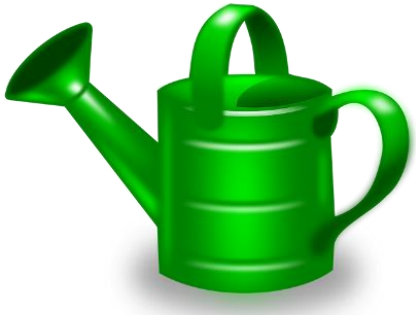

How much money do you need?

Price:$26.88

$27.00 | $25.00 | $26.00

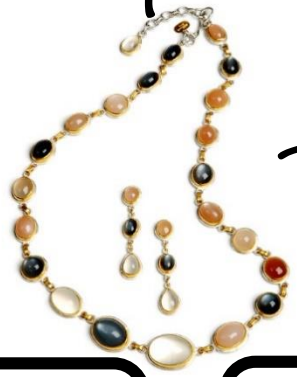

How much money do you need?

Price:$20.45

$20.00 | $19.00 | $21.00

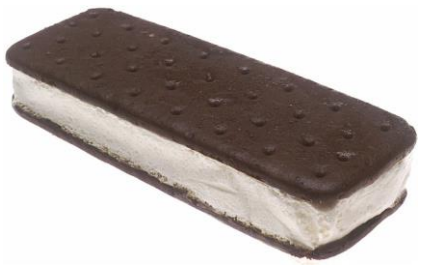

How much money do you need?

Price:$0.89

$1.00 | $0.90 | $0.88

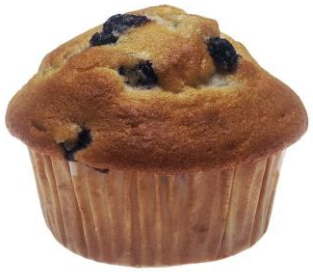

How much money do you need?

Price:$5.20

$5.00 | $6.00 | $4.00

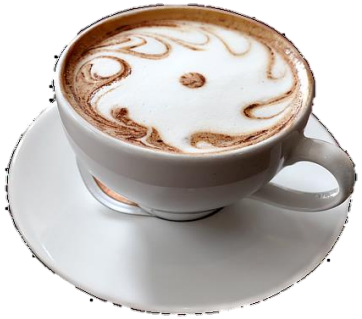

How much money do you need?

Price:$8.32

$9.00 | $8.00 | $7.00

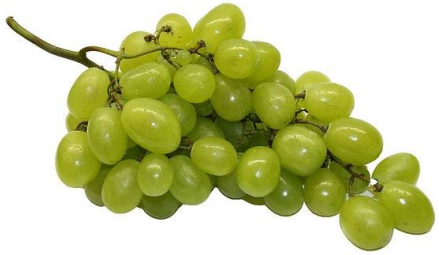

How much money do you need?

Price:$9.75

$10.00 | $8.00 | $9.00

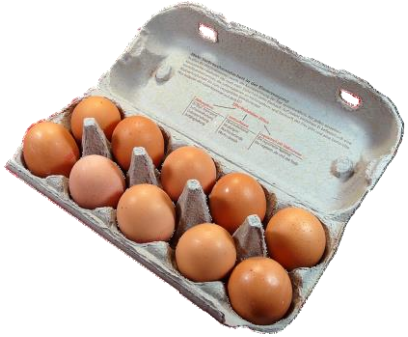

How much money do you need?

Price:$5.88

$6.00 | $4.00 | $5.00

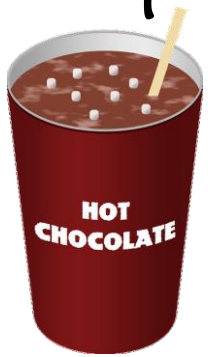

How much money do you need?

Price:$7.25

$8.00 | $7.00 | $6.00

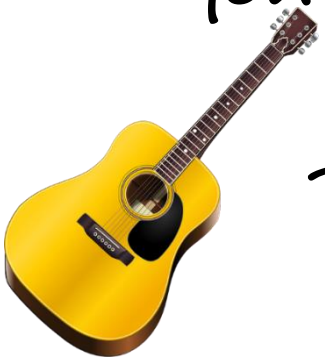

How much money do you need?

Price:$55.12

$56.00 | $54.00 | $55.00

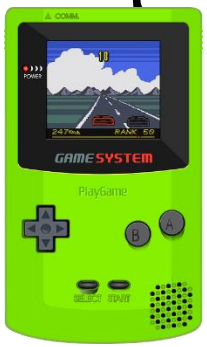

How much money do you need?

Price:$42.35

$41.00 | $42.00 | $43.00

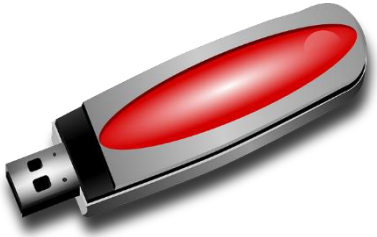

How much money do you need?

Price:$18.38

$19.00 | $17.00 | $18.00

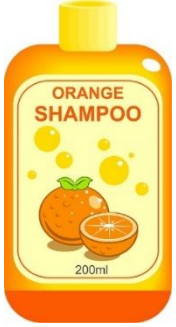

How much money do you need?

Price:$11.84

$11.00 | $12.00 | $10.00

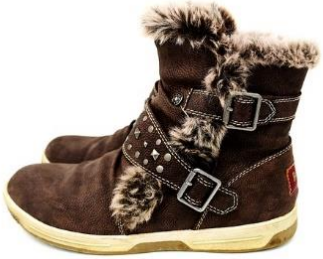

How much money do you need?

Price:$30.15

$29.00 | $31.00 | $30.00

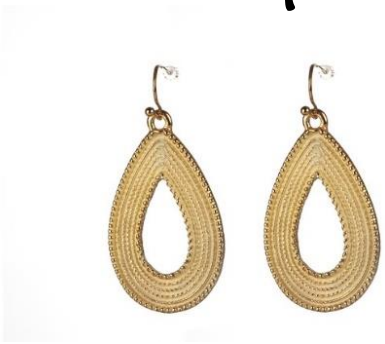

How much money do you need?

Price:$25.80

$26.00 | $24.00 | $25.00

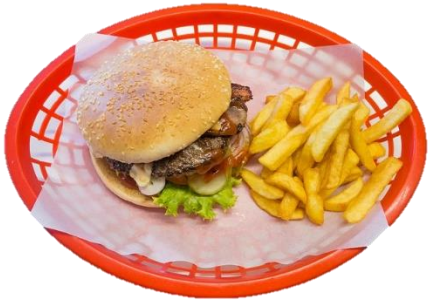

How much money do you need?

Price:$8.15

$7.00 | $9.00 | $8.00

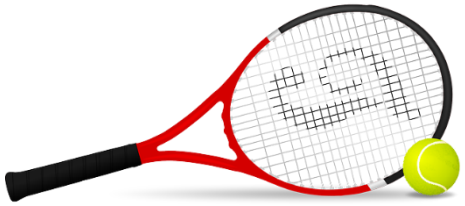

How much money do you need?

Price:$32.55

$31.00 | $32.00 | $33.00

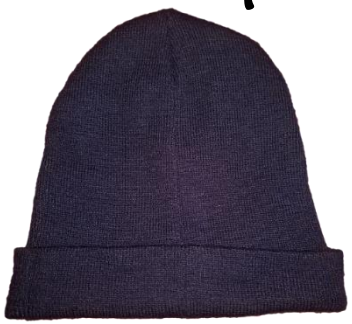

How much money do you need?

Price:$6.18

$7.00 | $5.00 | $6.00

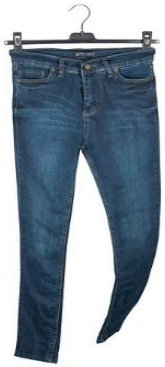

How much money do you need?

Price:$33.41

$33.00 | $34.00 | $32.00

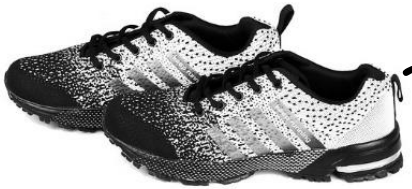

How much money do you need?

Price:$34.21

$33.00 | $35.00 | $34.00

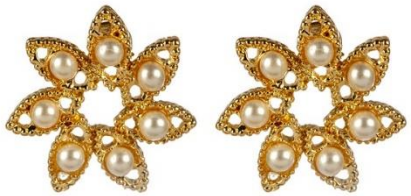

How much money do you need?

Price:$28.41

$29.00 | $27.00 | $28.00

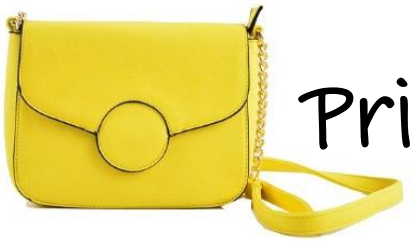

How much money do you need?

Price:$35.60

$35.00 | $36.00 | $34.00

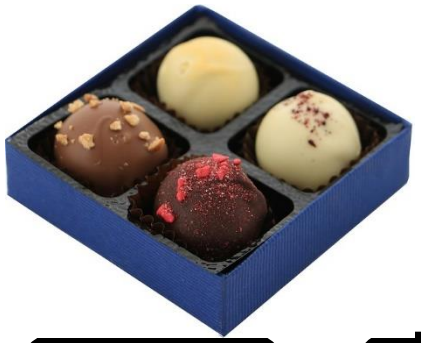

How much money do you need?

Price:$19.07

$18.00 | $20.00 | $19.00

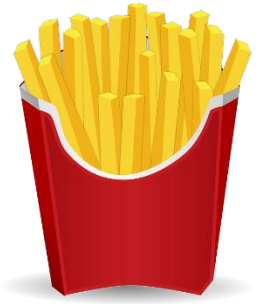

How much money do you need?

Price:$2.07

$2.00 | $3.00 | $1.00

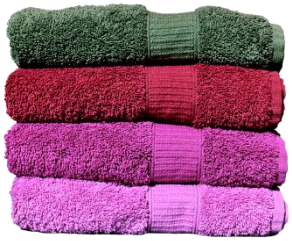

How much money do you need?

Price:$9.08

$8.00 | $10.00 | $9.00

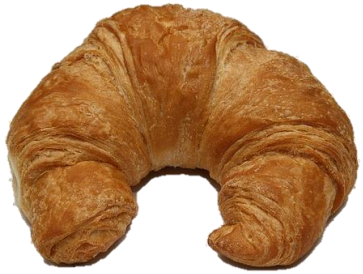

How much money do you need?

Price:$6.79

$7.00 | $5.00 | $6.00

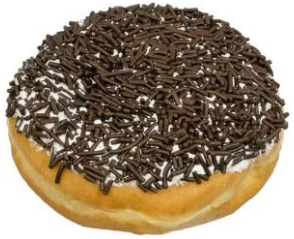

How much money do you need?

Price:$0.89

$.90 | $1.00 | $0.80

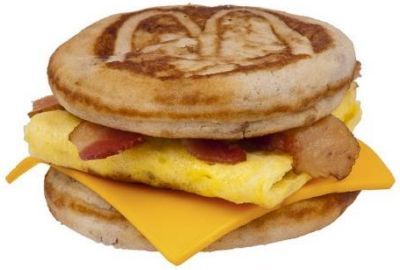

How much money do you need?

Price:$4.41

$5.00 | $4.00 | $3.00

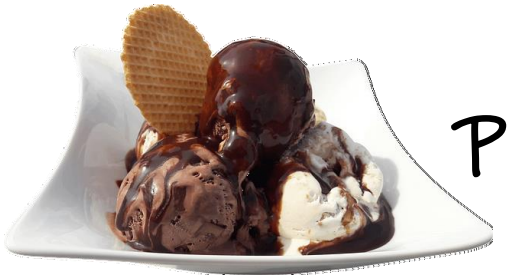

How much money do you need?

Price:$11.51

$10.00 | $12.00 | $11.00

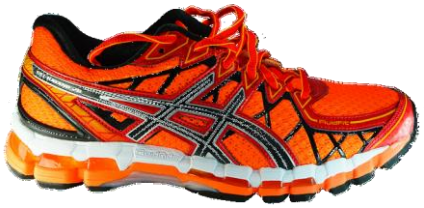

How much money do you need?

Price:$36.13

$36.00 | $37.00 | $35.00

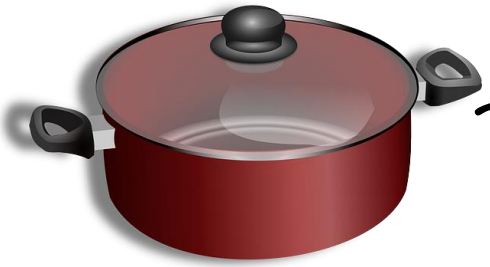

How much money do you need?

Price:$40.62

$41.00 | $40.00 | $39.00

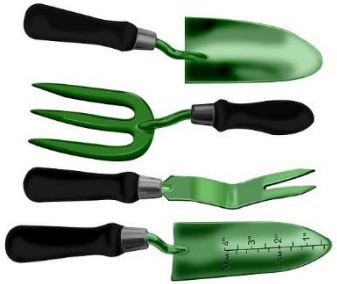

How much money do you need?

Price:$27.31

$26.00 | $28.00 | $27.00

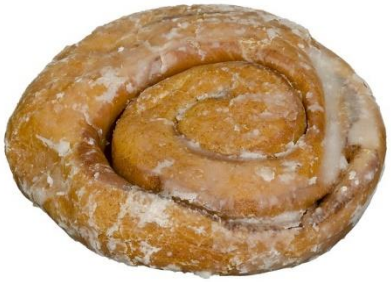

How much money do you need?

Price:$0.25

$1.00 | $0.27 | $0.26

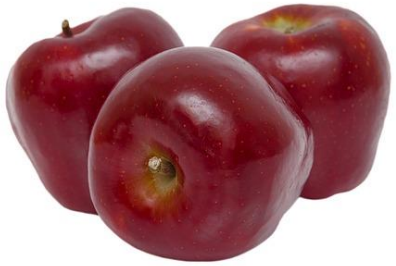

How much money do you need?

Price:$4.07

$3.00 | $5.00 | $4.00

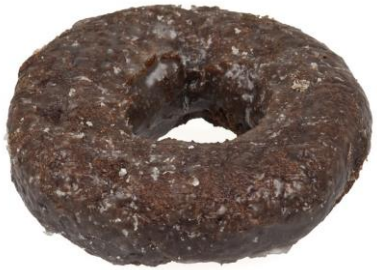

How much money do you need?

Price:$0.57

$0.59 | $0.58 | $1.00

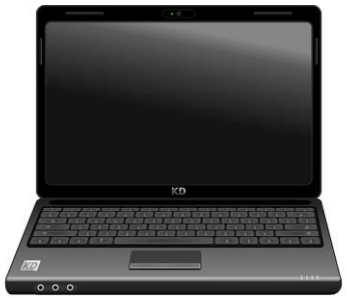

How much money do you need?

Price:$68.50

$69.00 | $67.00 | $68.00

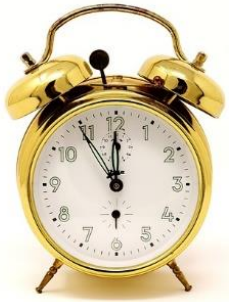

How much money do you need?

Price:$37.15

$38.00 | $36.00 | $37.00

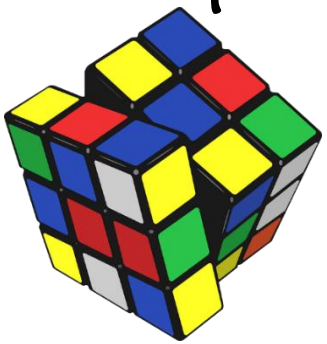

How much money do you need?

Price:$10.77

$10.00 | $9.00 | $11.00

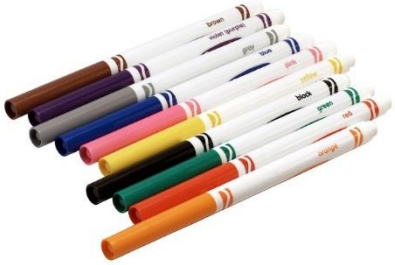

How much money do you need?

Price:$0.97

$0.98 | $1.00 | $0.99

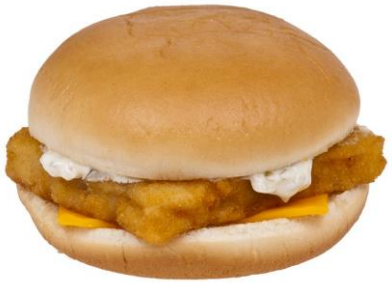

What is the next dollar-up?

Price:$1.25

Answer:_____

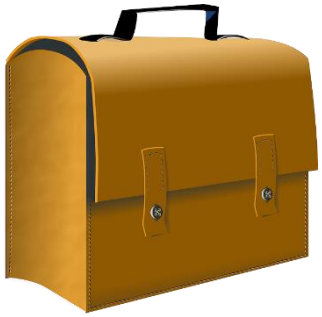

What is the next dollar-up?

Price:$8.50

Answer:_____

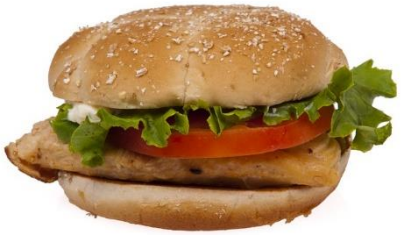

What is the next dollar-up?

Price:$2.50

Answer:_____

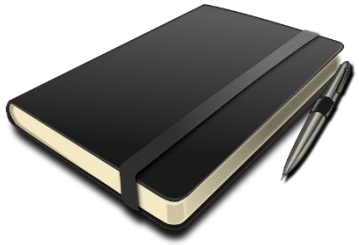

What is the next dollar-up?

Price:$5.75

Answer:_____

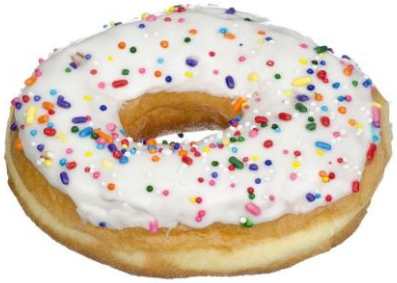

What is the next dollar-up?

Price:$0.75

Answer:_____

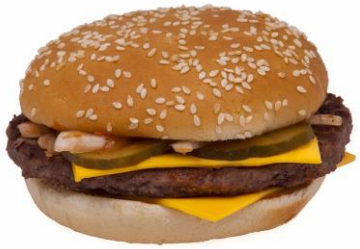

What is the next dollar-up?

Price:$1.75

Answer:_____

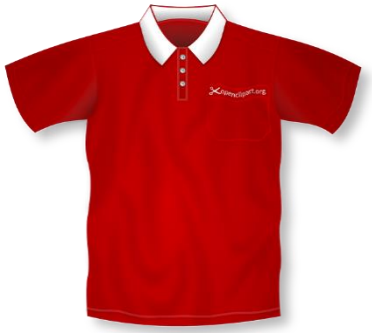

What is the next dollar-up?

Price:$6.40

Answer:_____

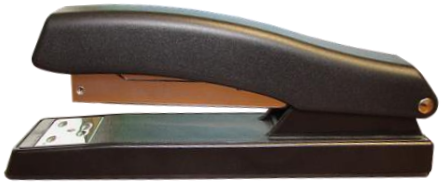

What is the next dollar-up?

Price:$3.15

Answer:_____

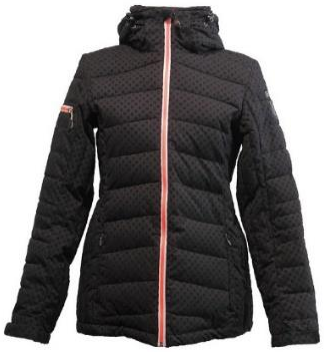

What is the next dollar-up?

Price:$28.80

Answer:_____

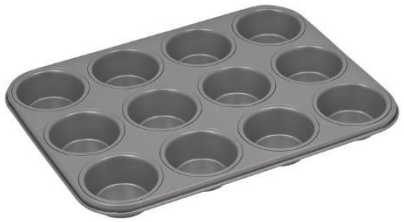

What is the next dollar-up?

Price:$12.70

Answer:_____

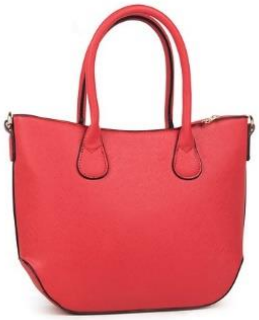

What is the next dollar-up?

Price:$24.18

Answer:_____

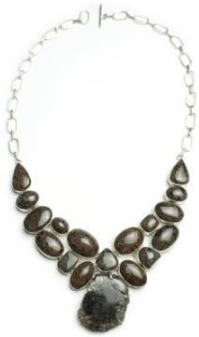

What is the next dollar-up?

Price:$15.64

Answer:_____

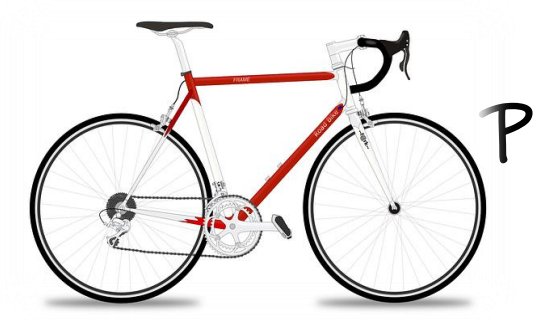

What is the next dollar-up?

Price:$47.32

Answer:_____

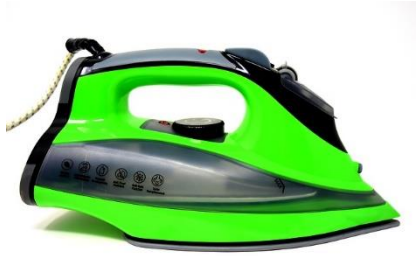

What is the next dollar-up?

Price:$31.88

Answer:_____

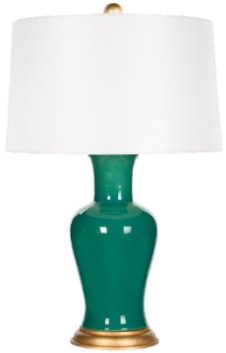

What is the next dollar-up?

Price:$17.88

Answer:_____

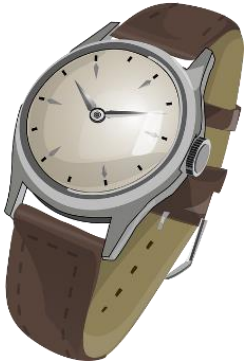

What is the next dollar-up?

Price:$54.72

Answer:_____

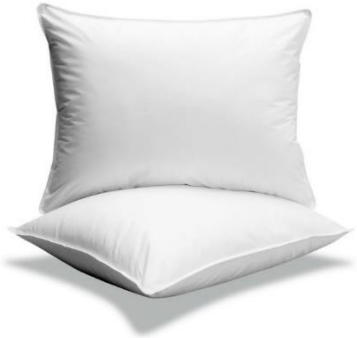

What is the next dollar-up?

Price:$19.87

Answer:_____

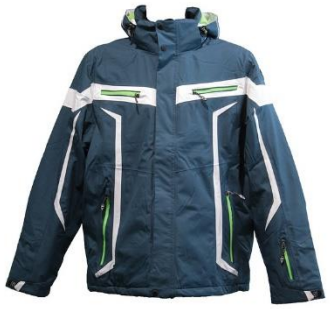

What is the next dollar-up?

Price:$45.90

Answer:_____

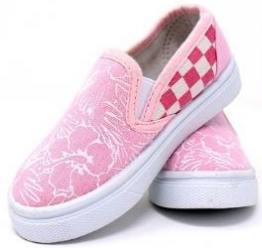

What is the next dollar-up?

Price:$14.50

Answer:_____

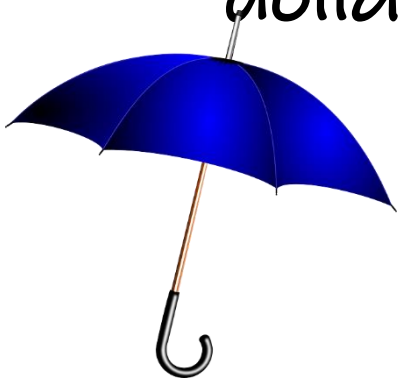

What is the next dollar-up?

Price:$16.75

Answer:_____

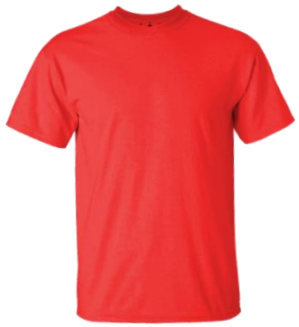

What is the next dollar-up?

Price:$7.30

Answer:_____

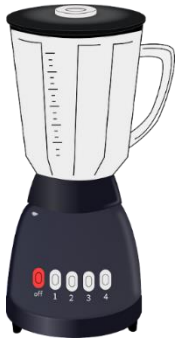

What is the next dollar-up?

Price:$22.60

Answer:_____

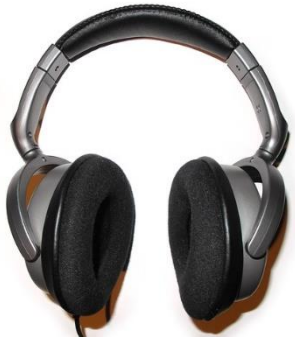

What is the next dollar-up?

Price:$50.19

Answer:_____

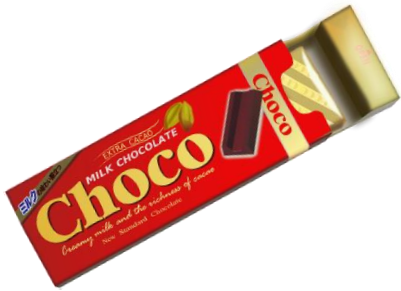

What is the next dollar-up?

Price:$2.98

Answer:_____

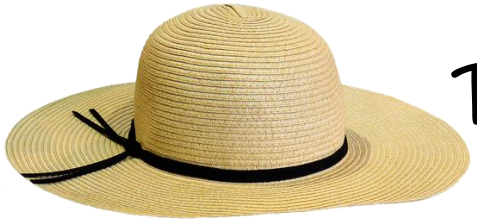

What is the next dollar-up?

Price:$11.89

Answer:_____

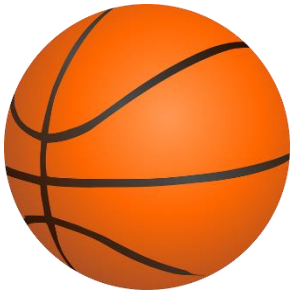

What is the next dollar-up?

Price:$21.77

Answer:_____

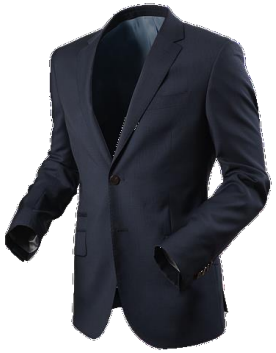

What is the next dollar-up?

Price:$75.50

Answer:_____

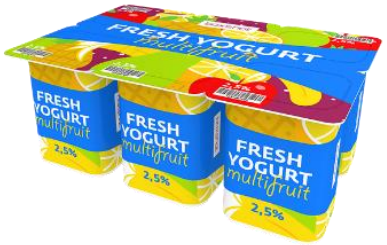

What is the next dollar-up?

Price:$3.88

Answer:_____

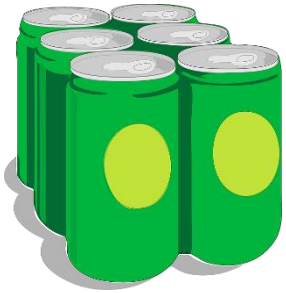

What is the next dollar-up?

Price:$3.50

Answer:_____

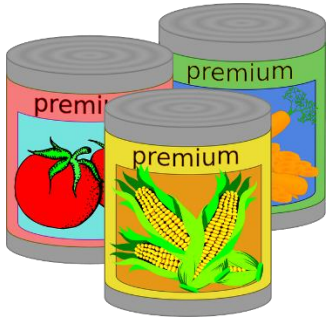

What is the next dollar-up?

Price:$2.25

Answer:_____

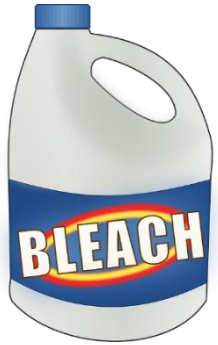

What is the next dollar-up?

Price:$4.88

Answer:_____

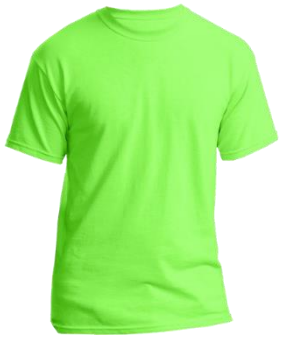

What is the next dollar-up?

Price:$9.97

Answer:_____

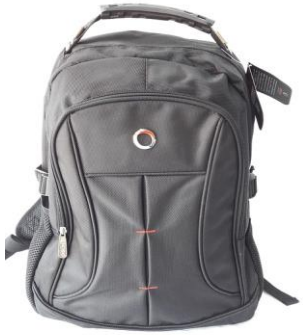

What is the next dollar-up?

Price:$14.26

Answer:_____

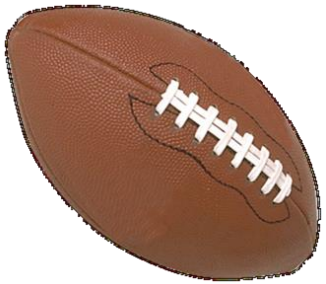

What is the next dollar-up?

Price:$10.65

Answer:_____

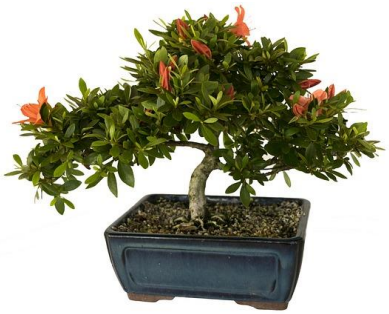

What is the next dollar-up?

Price:$29.10

Answer:_____

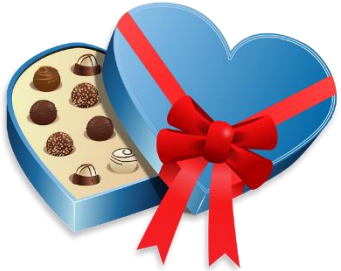

What is the next dollar-up?

Price:$7.50

Answer:_____

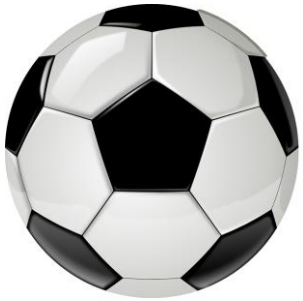

What is the next dollar-up?

Price:$8.39

Answer:_____

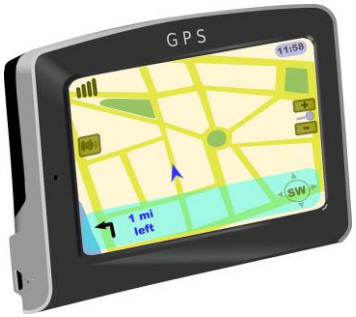

What is the next dollar-up?

Price:$49.15

Answer:_____

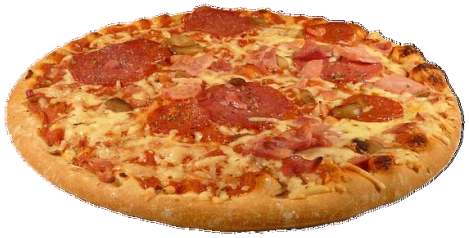

What is the next dollar-up?

Price:$9.05

Answer:_____

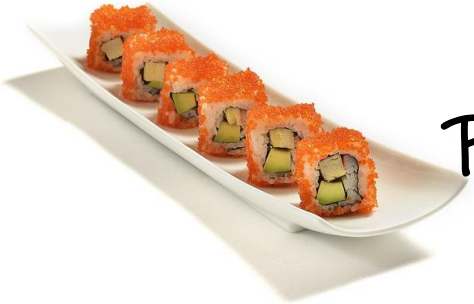

What is the next dollar-up?

Price:$13.80

Answer:_____

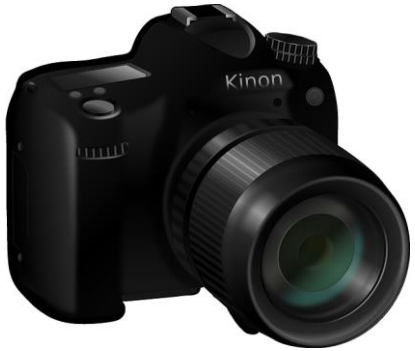

What is the next dollar-up?

Price:$59.50

Answer:_____

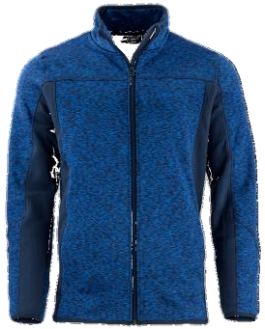

What is the next dollar-up?

Price:$24.79

Answer:_____

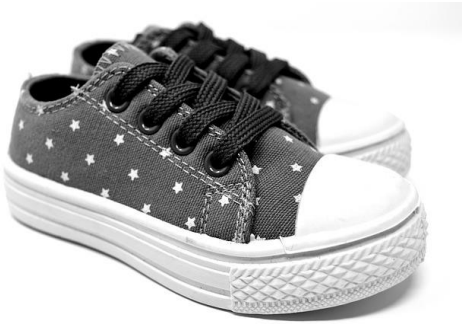

What is the next dollar-up?

Price:$16.25

Answer:_____

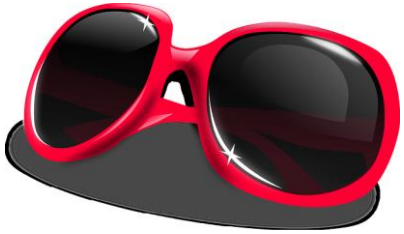

What is the next dollar-up?

Price:$21.77

Answer:_____

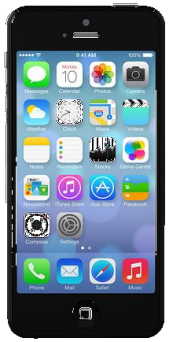

What is the next dollar-up?

Price:$69.05

Answer:_____

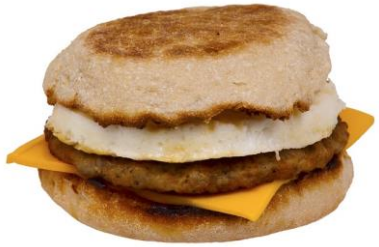

What is the next dollar-up?

Price:$6.19

Answer:_____

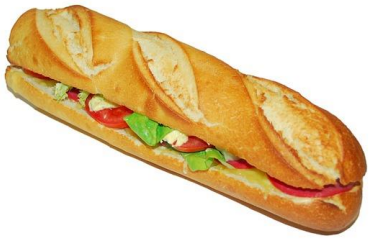

How much money do you need?

Price:$10.32

Answer:_____

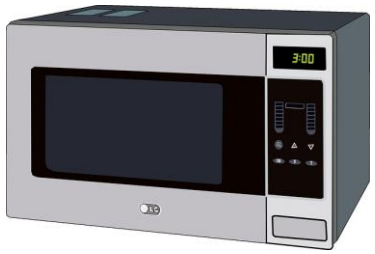

What is the next dollar-up?

Price:$18.98

Answer:_____

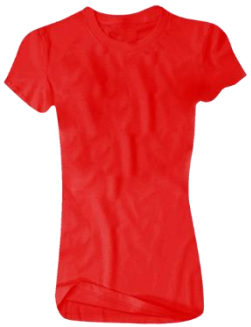

What is the next dollar-up?

Price:$15.88

Answer:_____

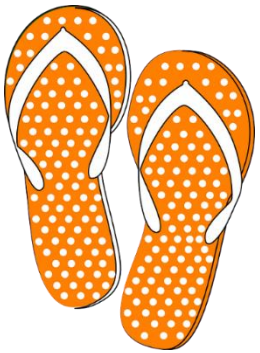

What is the next dollar-up?

Price:$13.55

Answer:_____

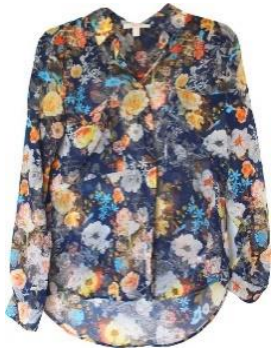

What is the next dollar-up?

Price:$20.99

Answer:_____

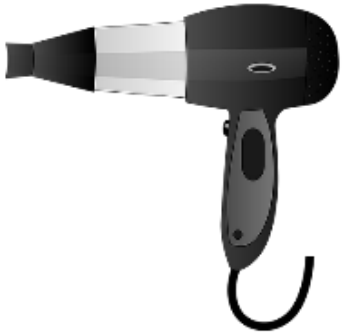

What is the next dollar-up?

Price:$27.75

Answer:_____

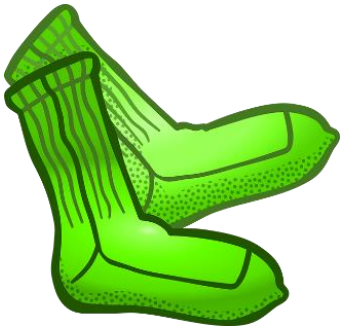

What is the next dollar-up?

Price:$9.25

Answer:_____

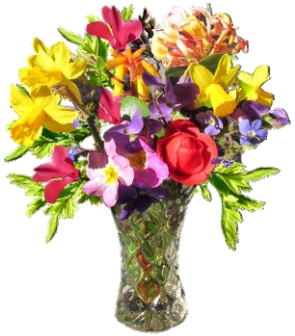

What is the next dollar-up?

Price:$23.90

Answer:_____

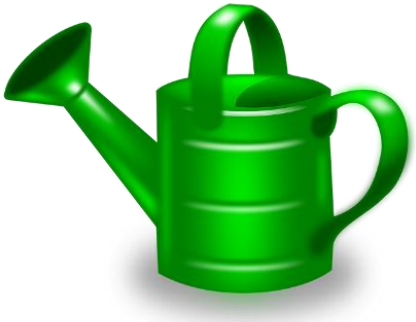

What is the next dollar-up?

Price:$26.88

Answer:_____

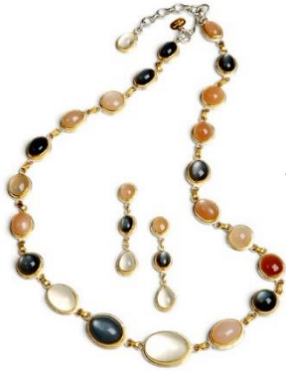

What is the next dollar-up?

Price:$20.45

Answer:_____

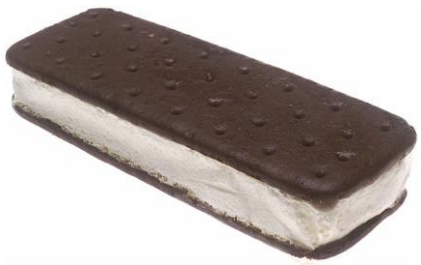

What is the next dollar-up?

Price:$0.89

Answer:_____

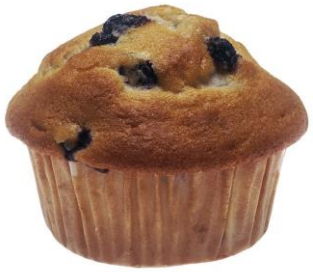

What is the next dollar-up?

Price:$5.20

Answer:_____

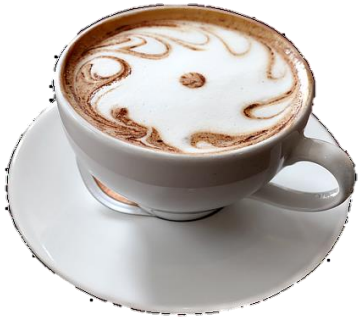

What is the next dollar-up?

Price:$8.32

Answer:_____

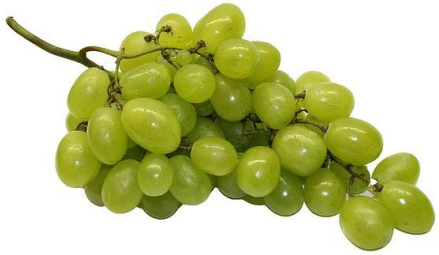

What is the next dollar-up?

Price:$9.75

Answer:_____

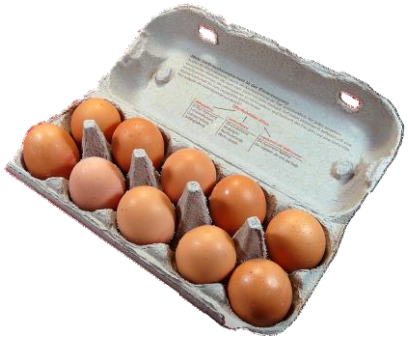

What is the next dollar-up?

Price:$5.88

Answer:_____

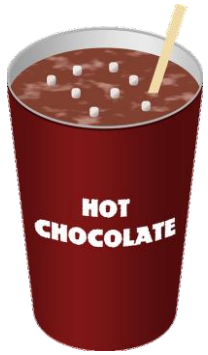

What is the next dollar-up?

Price:$7.25

Answer:_____

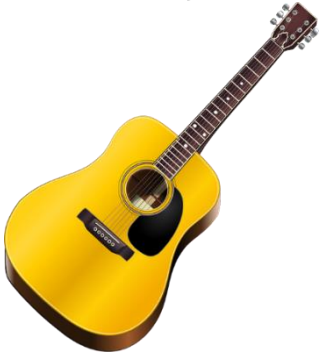

What is the next dollar-up?

Price:$55.12

Answer:_____

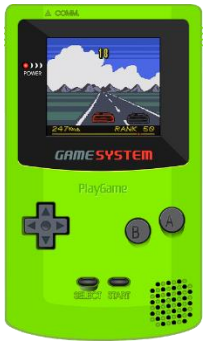

What is the next dollar-up?

Price:$42.35

Answer:_____

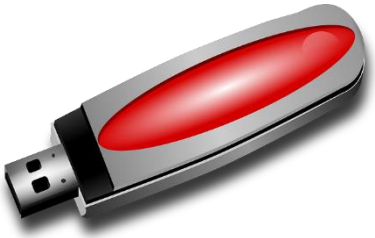

What is the next dollar-up?

Price:$18.38

Answer:_____

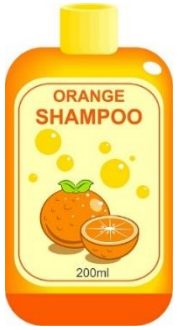

What is the next dollar-up?

Price:$11.84

Answer:_____

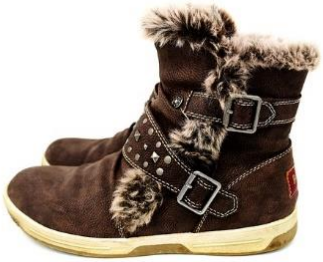

What is the next dollar-up?

Price:$30.15

Answer:_____

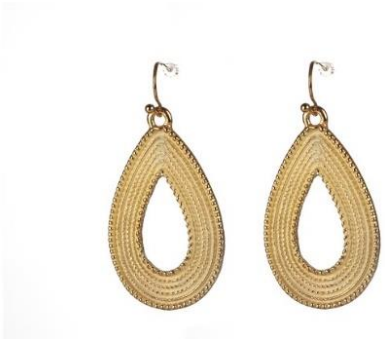

What is the next dollar-up?

Price:$25.80

Answer:_____

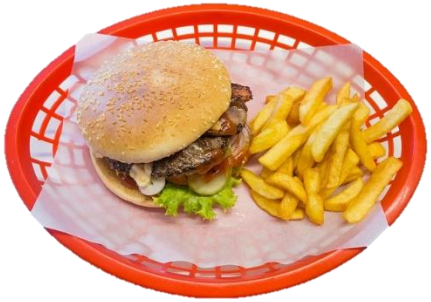

What is the next dollar-up?

Price:$8.15

Answer:_____

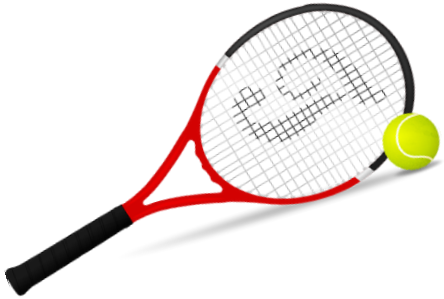

What is the next dollar-up?

Price:$32.55

Answer:_____

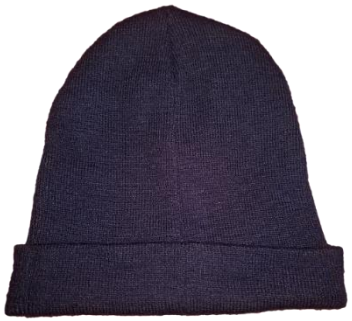

What is the next dollar-up?

Price:$6.18

Answer:_____

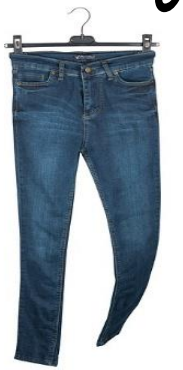

What is the next dollar-up?

Price:$33.41

Answer:_____

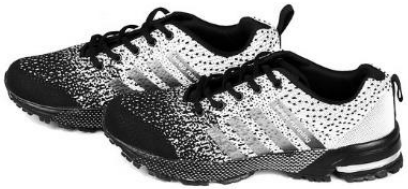

What is the next dollar-up?

Price:$34.21

Answer:_____

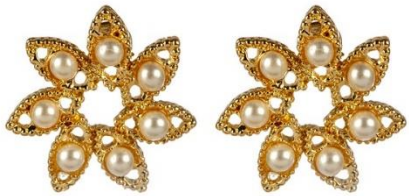

What is the next dollar-up?

Price:$28.41

Answer:_____

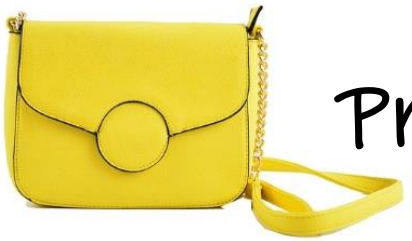

What is the next dollar-up?

Price:$35.60

Answer:_____

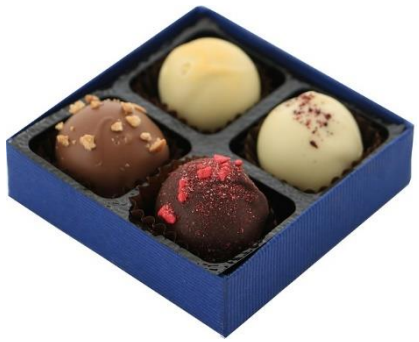

What is the next dollar-up?

Price:$19.07

Answer:_____

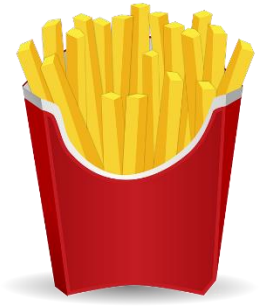

What is the next dollar-up?

Price:$2.07

Answer:_____

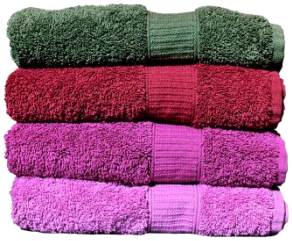

What is the next dollar-up?

Price:$9.08

Answer:_____

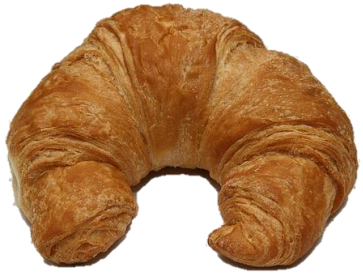

What is the next dollar-up?

Price:$6.79

Answer:_____

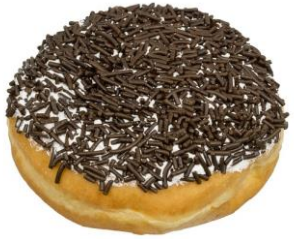

What is the next dollar-up?

Price:$0.89

Answer:_____

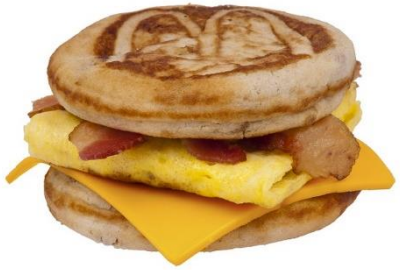

What is the next dollar-up?

Price:$4.41

Answer:_____

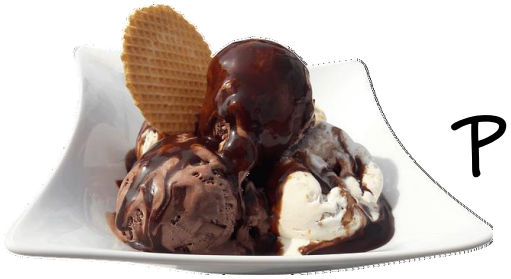

What is the next dollar-up?

Price:$11.51

Answer:_____

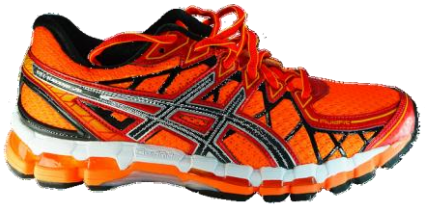

What is the next dollar-up?

Price:$36.13

Answer:_____

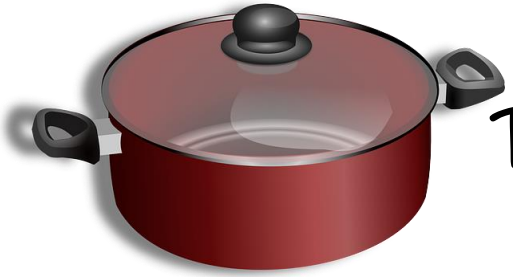

What is the next dollar-up?

Price:$40.62

Answer:_____

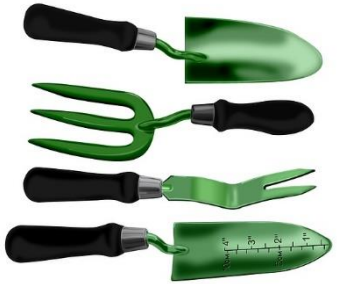

What is the next dollar-up?

Price:$27.31

Answer:_____

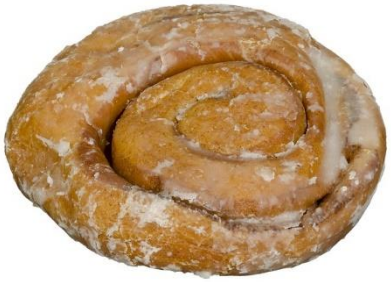

What is the next dollar-up?

Price:$0.25

Answer:_____

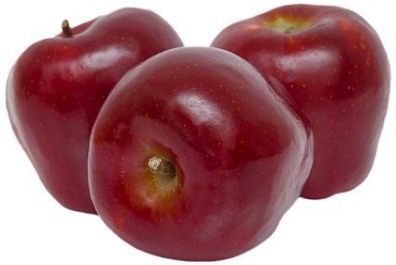

What is the next dollar-up?

Price:$4.07

Answer:_____

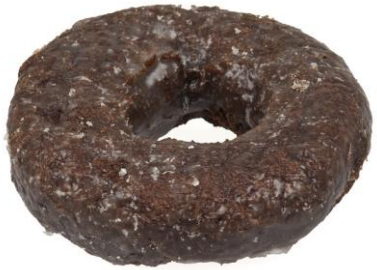

What is the next dollar-up?

Price:$0.57

Answer:_____

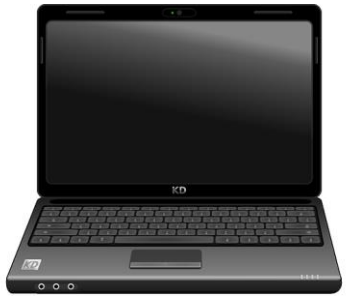

What is the next dollar-up?

Price:$68.50

Answer:_____

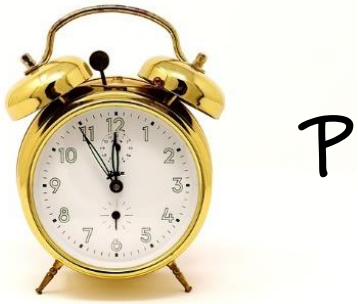

What is the next dollar-up?

Price:$37.15

Answer:_____

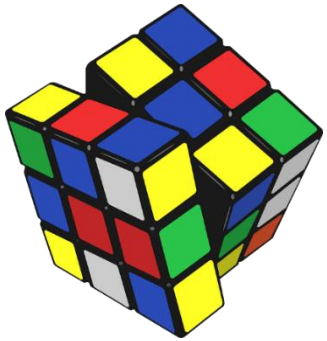

What is the next dollar-up?

Price:$10.77

Answer:_____

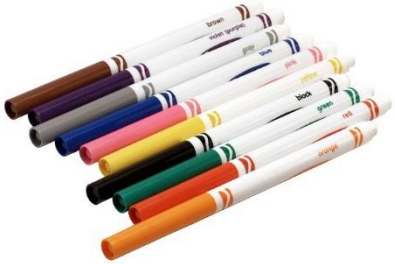

What is the next dollar-up?

Price:$0.97

Answer:_____